Find the total

1

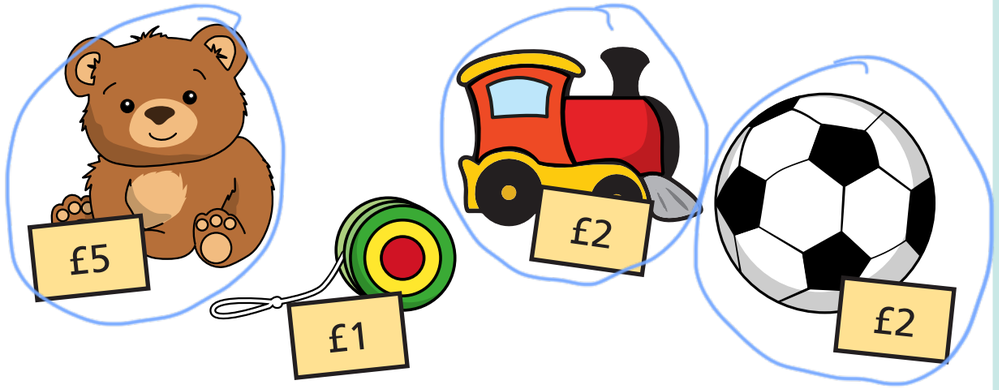

Annie wants to buy some new toys.

a) How much does it cost to buy the teddy and the yoyo?

£6

b) How much does it cost to buy the toy train and the football?

£4

c) How much does it cost to buy one of everything?

£10

d) Annie has £9

Circle three items she could buy.

Compare answers with a partner.

2

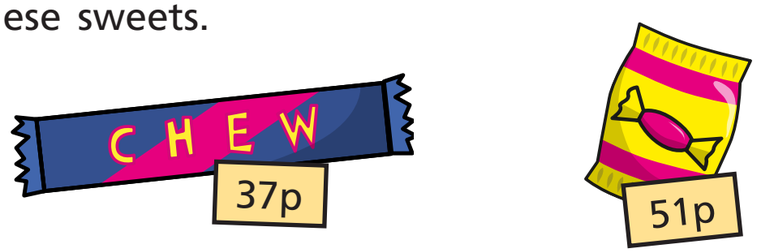

Whitney goes to the cinema and buys these sweets.

How much money does Whitney spend altogether?

88p

3 Complete the statements.

a) £3 + 42p = £ 3 and 42 p

b) £7 + 96 p = £7 and 96p

c) £ 11 + 3p = £11 and 3 p

d) £ 18 and 53p = 50p + 3p + £18

e) £10 + 20 p + 50p = £10 and 70p

© White Rose Maths 2019

4 Complete the bar models.

a)

88p	
60p	28p

b)

£80	
£21	£59

c)

£4 and 70p		
23p	£4	47p

5

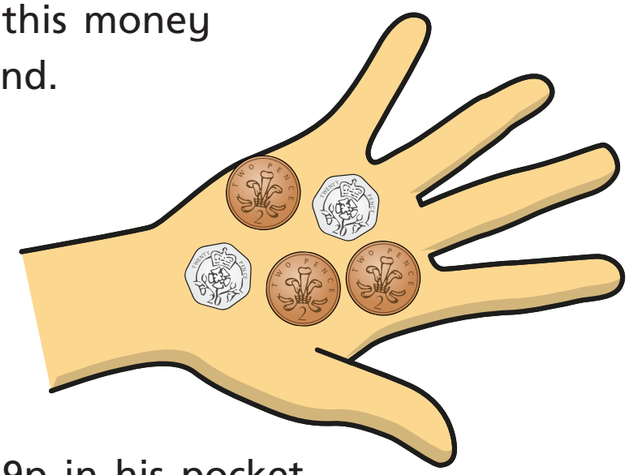

Ron has this money in his hand.

He has 29p in his pocket.

How much money does Ron have altogether?

75p

6

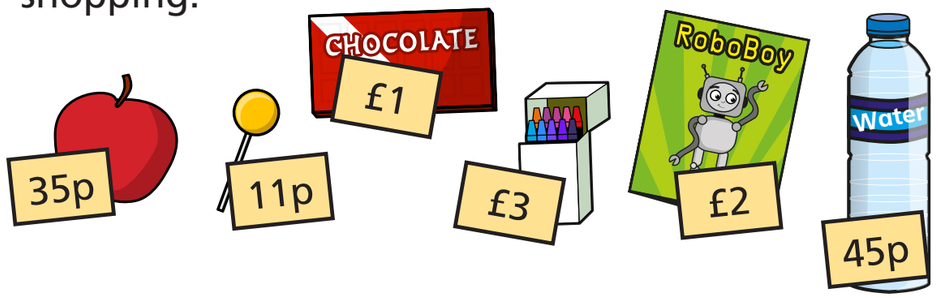

Dexter, Tommy, Alex and Rosie are going shopping.

a) Dexter buys a comic book and a chocolate bar.

How much does Dexter spend? £3

b) Tommy buys a bottle of water, a lollipop and an apple.

How much does Tommy spend? 91p

c) Alex buys 2 lollipops and a box of crayons.

How much does Alex spend?

£ 3 and 22 p

d) Rosie spends £3 and 80p

What items could Rosie have bought?

Crayons, water & apple

Compare answers with a partner.

© White Rose Maths 2019